Homework Assignment 3C1

(To be used following Lesson 8)

Name: _____ Date: _____

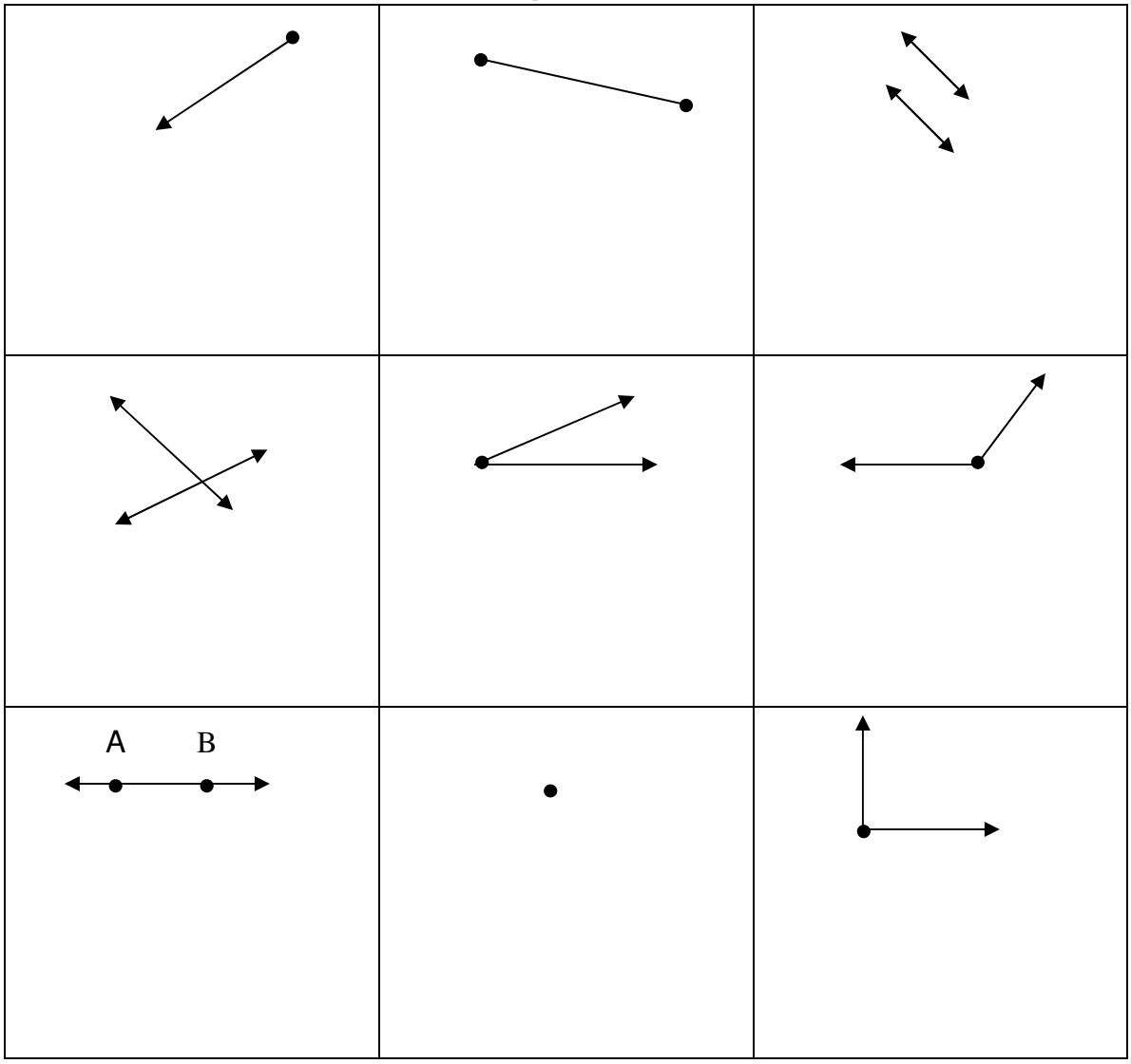

Write the name for each figure pictured below:

Word Bank:

line●point●parallel lines●right angle
ray●intersecting lines●obtuse angle●acute angle●line segment

Lessons 8-11 Subconcept: Conjectures about geometric properties can be made and tested.
Developing Geometric Logic: Shapes and Paths
Math Out of the Box™ Clemson University